Friday 5th June – rapid reasoning

Q1 Two decimal numbers add together to equal 1.

One of the numbers is 0.007.

What is the other number?

_____

1 mark

Q2 Pineapples are delivered to supermarkets in trays of 14.

Save-a-lot supermarket ordered 462 pineapples.

How many trays of pineapples will they receive?

pineapples

Q3

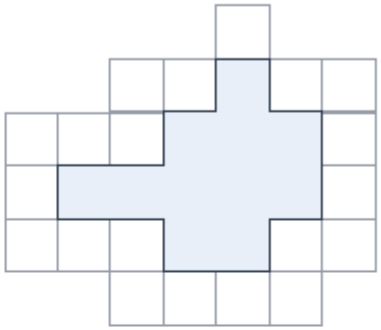

Here is a set of squares around a shaded space.

What is the area of the shaded space?

squares

1 mark

Q1 Write in the missing digits.

223 × ☐7 = 14,94☐

1 mark

Q2

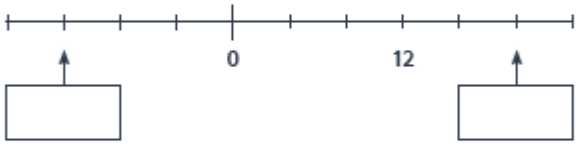

Here is part of a number line.

Fill in the missing boxes.

2 marks

Q3 What is 686 minutes in hours and minutes?

☐ hours and ☐ minutes

1 mark

Q1 Two decimal numbers add together to make 2.5.

One number is 1.04.

What is the other number?

☐

1 mark

Q2 Three prime numbers multiply together to make 385.

Complete the missing numbers.

☐ × ☐ × ☐ = 385

1 mark

Q3 Lily says, "to convert any fraction to a decimal, you just divide the numerator by 10."

For example, $\frac{3}{10} = 0.3$ as $3 \div 10 = 0.3$.

Lily is not correct.

Explain why Lily is not correct.

1 mark

Q1 Each coach from Raven Coaches seats 45 people.

Key Stage 2 at Bayview Primary is going on a trip.

There are 240 children in Key Stage 2. For every 10 children, one adult must go on the trip.

How many coaches does Bayview Primary need to book?

coaches

3 marks

Q2 **Place these numbers in order, starting with the smallest.**

499,999 98,483 564,854 578,843 564,843

1 mark

Q3 Two decimal numbers add together to make 3.05.

One number is 1.003.

What is the other number?

1 mark

Q1 Leah and Gracie each buy a meal from a fast food restaurant.

Leah gets 5p change from £4.00.

Gracie gets £6.25 change from £10.00.

How much more does Leah pay than Gracie?

2 marks

Q2 Rose knows that 86 × 4 = 344.

Explain how she can use this information to find the answer 186 × 4.

1 mark

Q3 Complete this table.

Number	Rounded to the nearest whole number
5.5	
6.49	
5.099	
3.94	

2 marks